F I Ş Ă D E L A B O R A T O R 2.2

TEMA: MAȘINI ELECTRICE. MOTORUL DE CURENT CONTINUU.

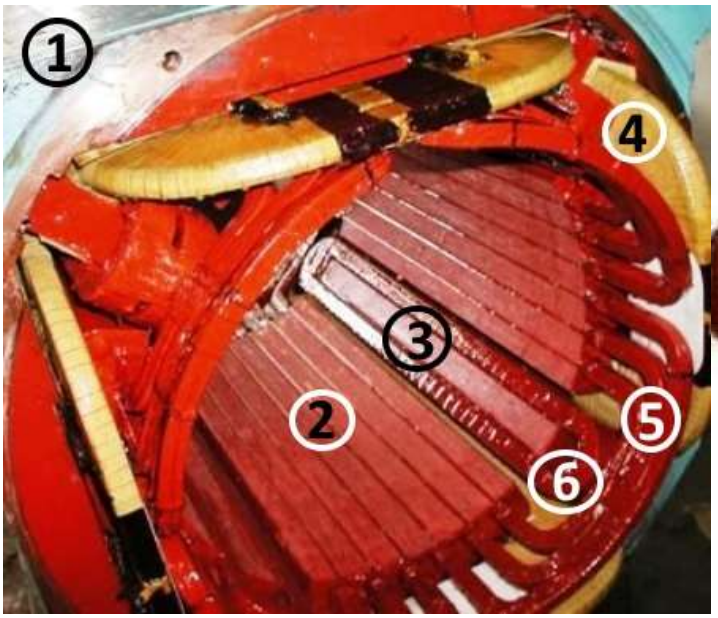

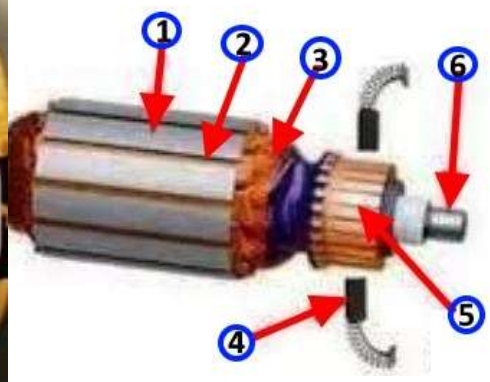

A. **Precizează elementele constructive ale motorului electric de curent continuu din imaginea de mai jos:**

STATOR:

1 - ……

2 - ……

3 - ……

4 - ……

5 - ……

6 - ……

ROTOR:

1 - ……

2 - ……

3 - ……

4 - ……

5 - ……

6 - ……

B. Notează înfășurările din imaginile de mai jos și precizează pentru fiecare caz în parte tipul conexiunii:

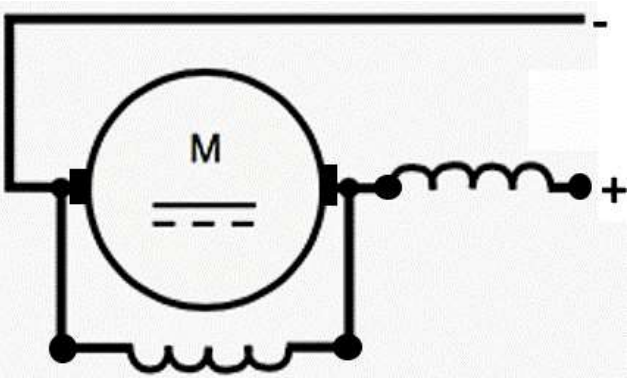

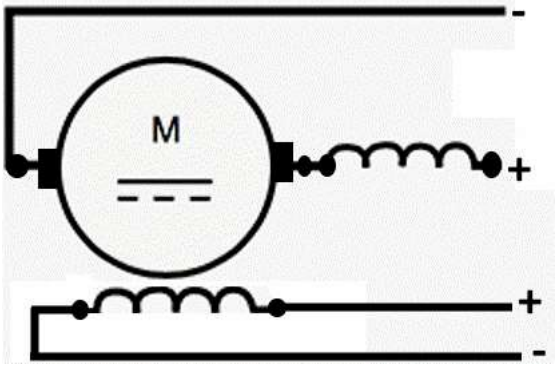

…….. ……

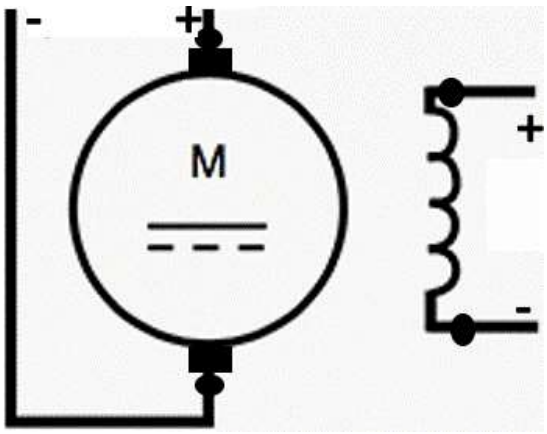

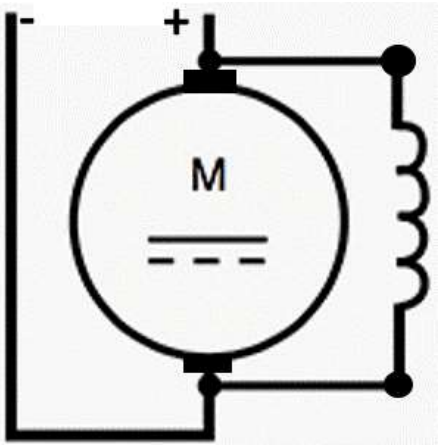

…….. ……..

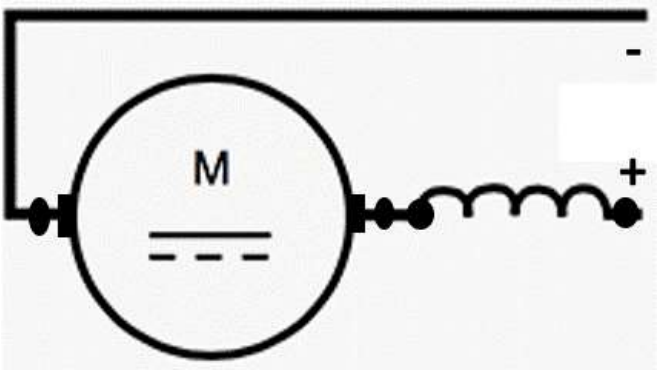

……..